Estimate and measure length

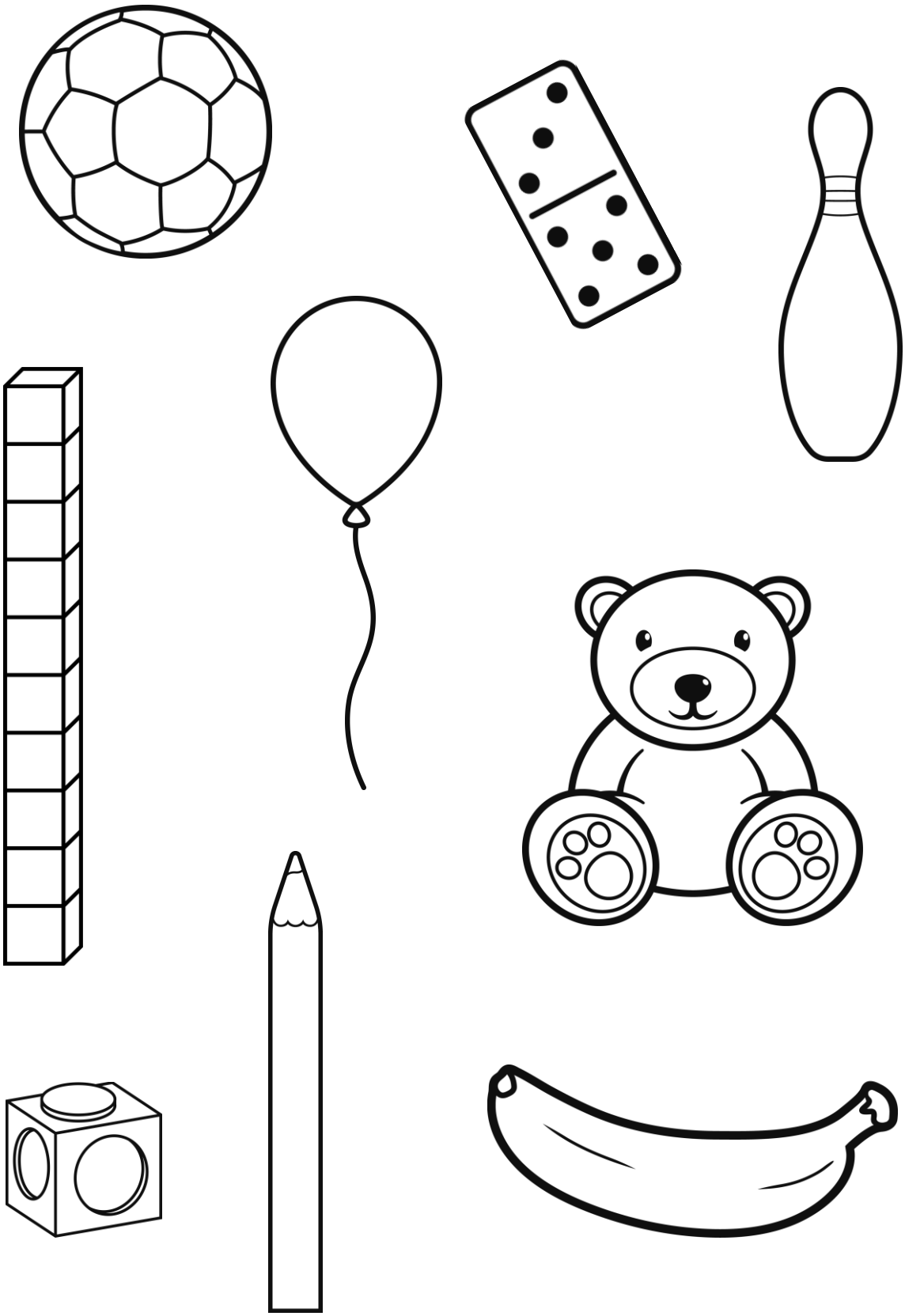

Estimate the length / height of each item then measure to the nearest centimetre.

© Primary Stars Education

Length & height

Place two objects in the box to compare.

.

Compare the objects. Repeat this using different objects.

_____ is taller than _____.

_____ is shorter than _____.

_____ is longer than _____.

© Primary Stars Education